# Examination Paper

# Music Theory Grade 5

Time Allowed: 2 hours

Answer all questions on this paper

**Students Name**

**Total Marks out of 100**

**1a** Rewrite this melody with the notes grouped correctly. Change the direction of the stems if necessary.

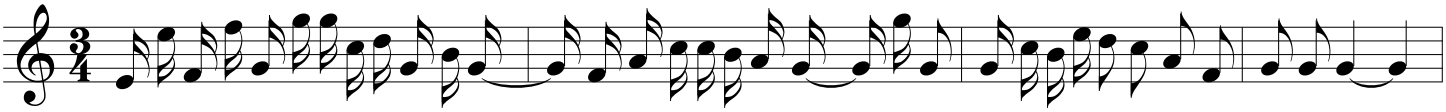

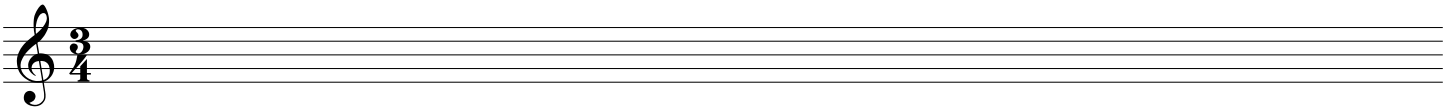

**1b** Draw one note that equals the value of the given group.

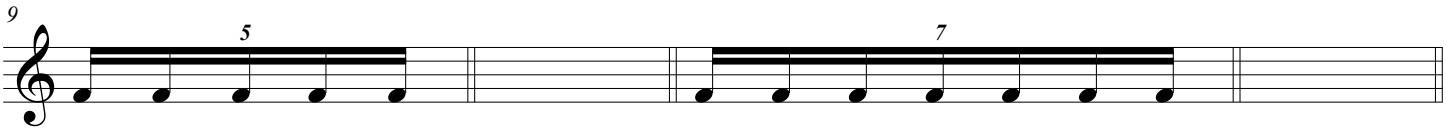


**10 Marks**

2 Write a rhythm for these words, using one note for each syllable. Add a time signature.

I want you to pick - le my brain.

**10 Marks**

**3** Read each question carefully and complete the following scales:

E flat major, ascending and descending, with accidentals.

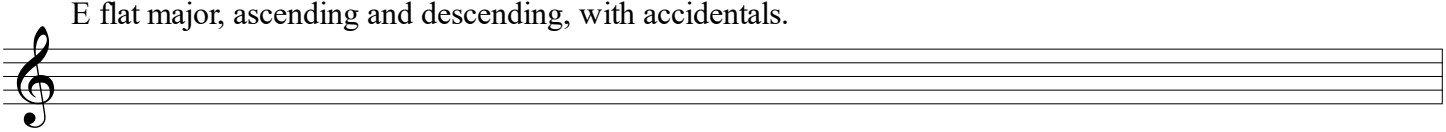

C harmonic minor, descending, with key signature.

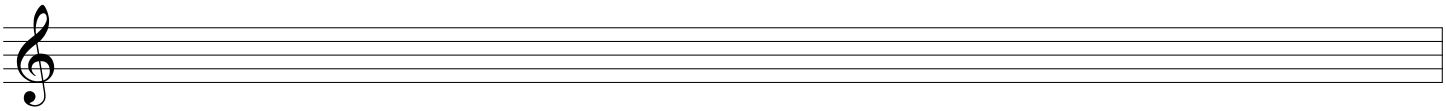

G sharp melodic minor, ascending with key signature.

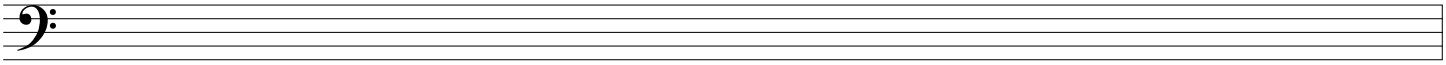

B Major, ascending and descending, with accidentals.

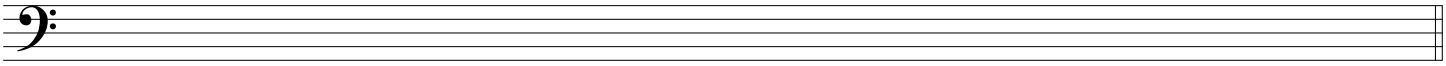

**10 Marks**

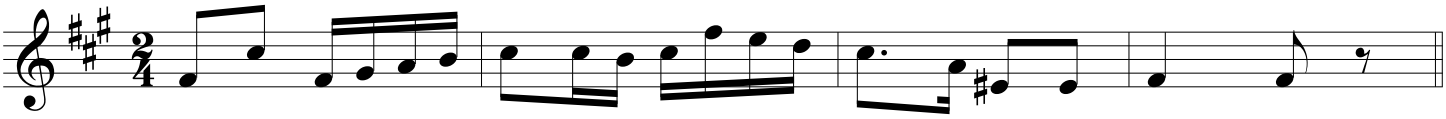

**4a** Name the key in which this tune is written:

Key _____

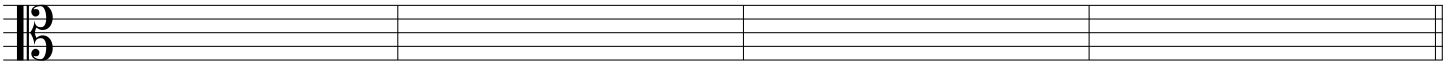

**4b** Rewrite the tune at the same pitch, using the alto (C) clef.
Include the key and time signatures.

**10 Marks**

**5**

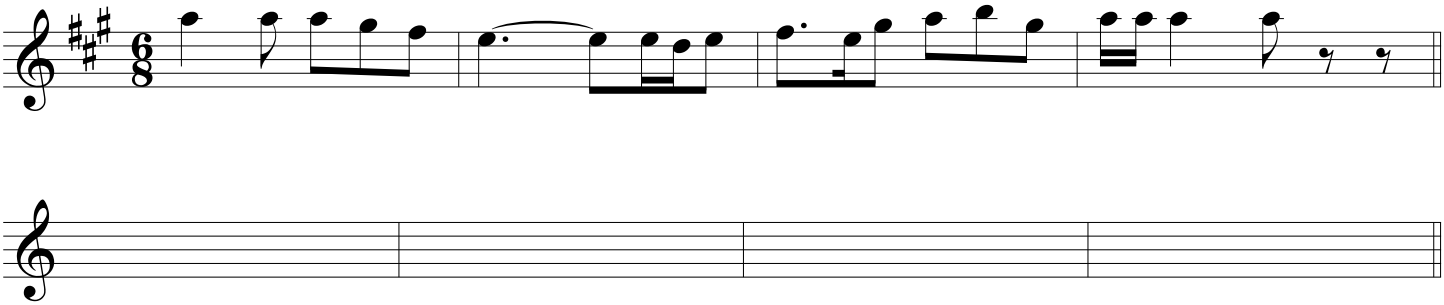

Transpose this melody into the key a major third lower. Add the new key signature:

**10 Marks**

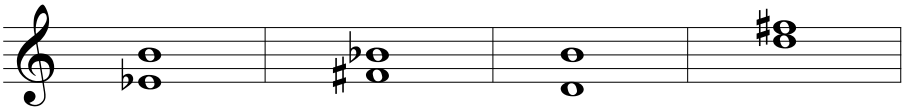

**6a** Fully describe each interval

_____ _____ _____ _____

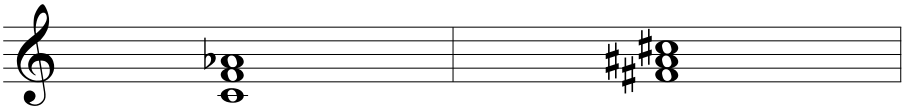

**6b** Name the key of each of these tonic triads and state the position (root, 1st or 2nd inversion).

Key: _____ _____

Position: _____ _____

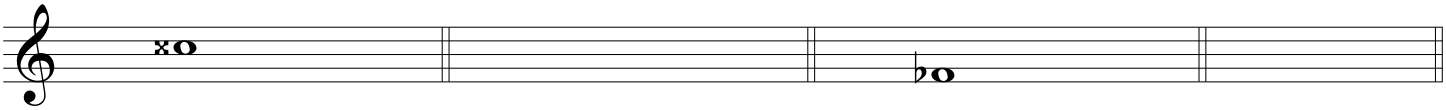

**6c** Draw another note which sounds exactly the same as the note given.

**10 Marks**

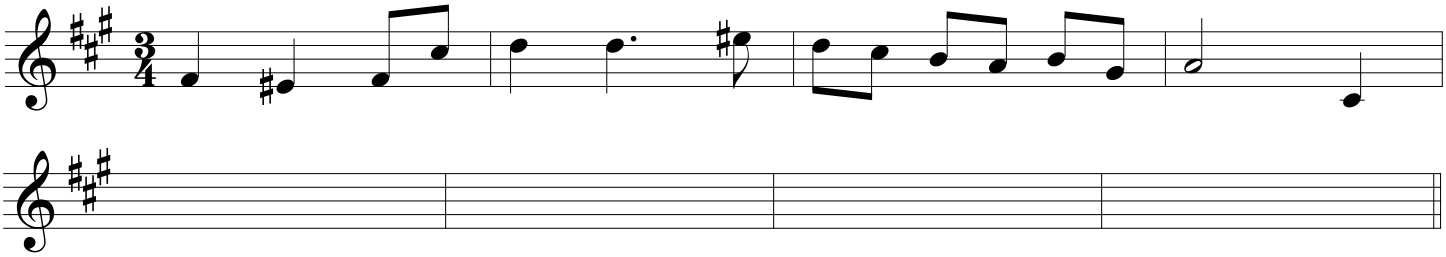

**7a** Add four bars to the given opening to complete the melody. End on the tonic.

**7b** Now phrase the completed melody. Also add a tempo marking and appropriate expression markings.

**10 Marks**

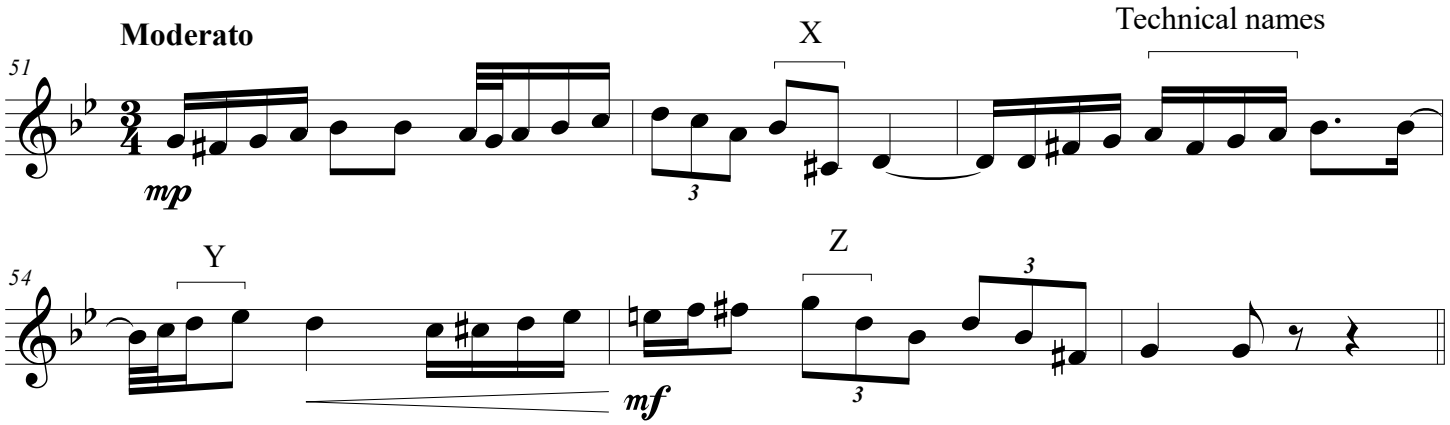

Study this piece of music, then answer questions 8 and 9

**8** (i) Which key is the piece in? _____ and what is the relative key? _____

(ii) Give the technical names of the four notes under the brackets in bar 3.

_____ _____ _____ _____

(iii) Name the marked intervals, X,Y and Z

X _____ Y _____ Z _____

**10 Marks**

**9** (i) Draw a circle around a chromatic scale.

(ii) If we were to double the value of all the notes in the piece but keeping the same effect, what would our new time signature be? _____

(iii) How much is the tied note (bar 2-3) worth? _____

(iv) Write an enharmonic equvalent of the note below.

(v)

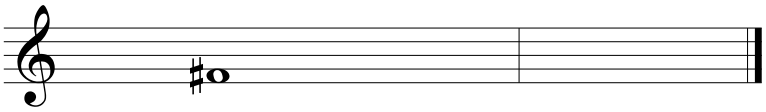

Name both of these notes.

_____ _____

**10 Marks**

**10** (i) To which orchestral family doesn the clarinet belong to? _____

(ii) Name the string instrument that uses the Alto clef. _____

(iii) Name the highest pitched woodwind instrument. _____

(iv) Name the string instrument that plays the highest note. _____

(v) Name three percussion instruments. _____

(vi) Name three instruments that belong to the brass family. _____

**10 Marks**